#3

How many are in each box?

Circle the correct number

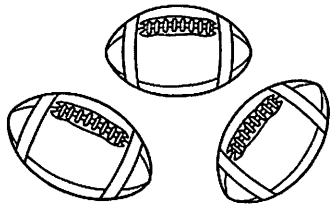

5 3 2

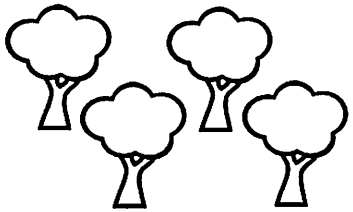

3 1 4

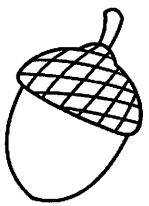

1 3 2

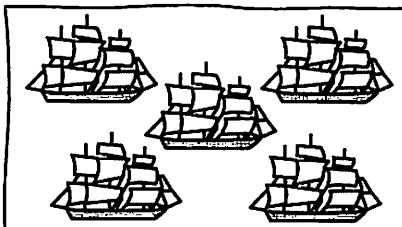

4 5 2

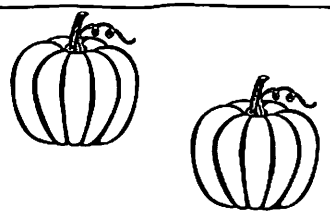

3 4 2